University of Washington – Computer Science & Engineering

Winter 2022 Instructor: Justin Hsia 2022-02-01

# CSE 369 QUIZ 1

Name: _____

Student ID Number: _____

Please do not turn the page until 12:30.

## Instructions

- This quiz contains 3 pages, including this cover page. You may use the backs of the pages for scratch work.
- Please clearly indicate (box, circle) your final answer.
- The quiz is closed book and closed notes.
- Please silence and put away all cell phones and other mobile or noise-making devices.
- Remove all hats, headphones, and watches.
- You have 20 (+5) minutes to complete this quiz.

## Advice

- Read questions carefully before starting. Read *all* questions first and start where you feel the most confident to maximize the use of your time.
- There may be partial credit for incomplete answers; please show your work.
- Relax. You are here to learn.

| Question | Points | Score |
|---|---|---|
| (1) CL Gates | 8 | |
| (2) K-map | 5 | |
| (3) Waveforms & Verilog | 12 | |
| Total: | 25 | |

## Question 1: Combinational Logic Gates [8 pts]

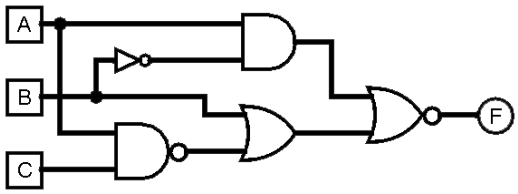

(A) Write out a Boolean expression for the circuit diagram below. *No need to simplify.* Remember to use + (OR), · (AND), and ¯ (NOT) as well as any necessary parentheses to make your answer unambiguous. [2 pts]

(B) Find a minimal implementation of the function below using only 2-input NOR gates. *We will only accept circuit diagrams.* [6 pts]

$$F = \overline{A}\overline{B} + C\overline{D}$$

---

## Question 2: Karnaugh Maps [5 pts]

Find the *minimum sum-of-products solution* for the K-map shown below.

A

| | | | |
|---|---|---|---|
| X | 0 | 0 | 1 |
| 0 | X | 0 | 0 |
| 1 | 0 | X | 1 |
| 1 | 0 | 1 | X |

C D

B

## Question 3: Waveforms & Verilog [12 pts]

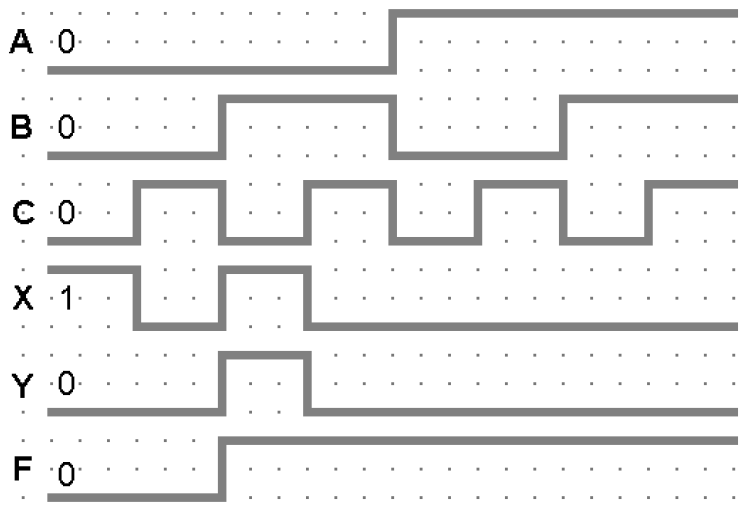

(A) Consider the Verilog simulated testbench waveforms shown. If we know that X and Y are outputs of 2-input logic gates, complete the module `Mystery` below. [7 pts]

```
module Mystery (F, A, B, C);
      output logic F;
      input  logic A, B, C;
      logic        X, Y;

      ________________________________;

      ________________________________;
      xnor   G3 (F, X, Y);
endmodule
```

(B) We only have the 2-input logic gates at right available to us. Given the logic delays shown, draw out the circuit diagram of the *fastest* implementation of the Verilog statement below. [5 pts]

| XOR | NAND | OR |
|---|---|---|
| 6 ns | 7 ns | 10 ns |

Hint: Build a truth table first.

```
assign F = B ^ (~A | B);
```